MME 2010
METALLURGICAL THERMODYNAMICS II

Chemical Reaction Equilibria

Chemical reactions take place in production of steel from liquid iron
Impurities in liquid iron are subjected to a reaction with gaseous oxygen

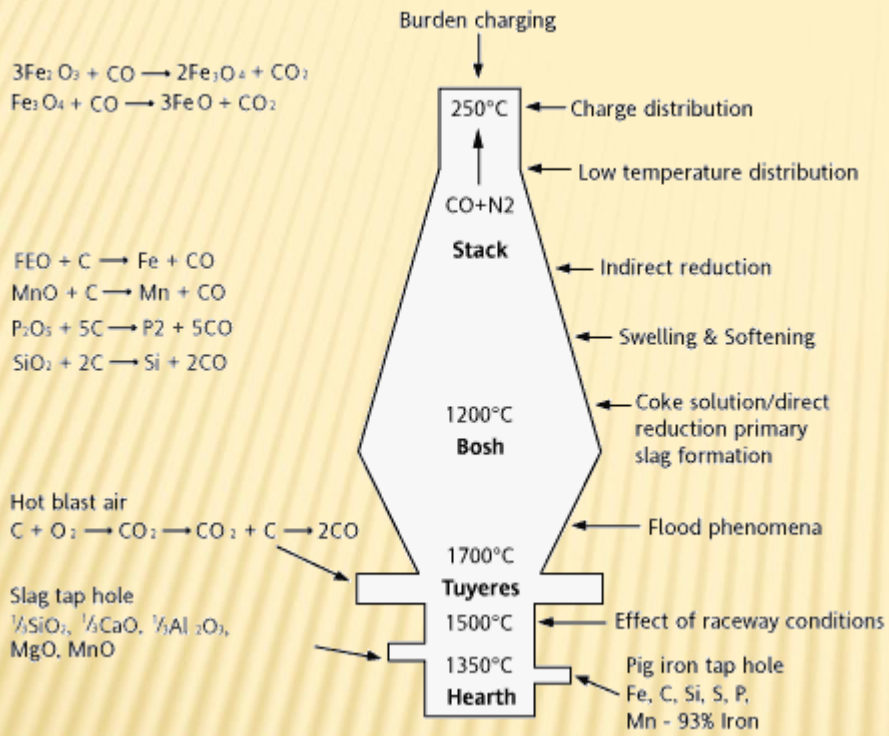

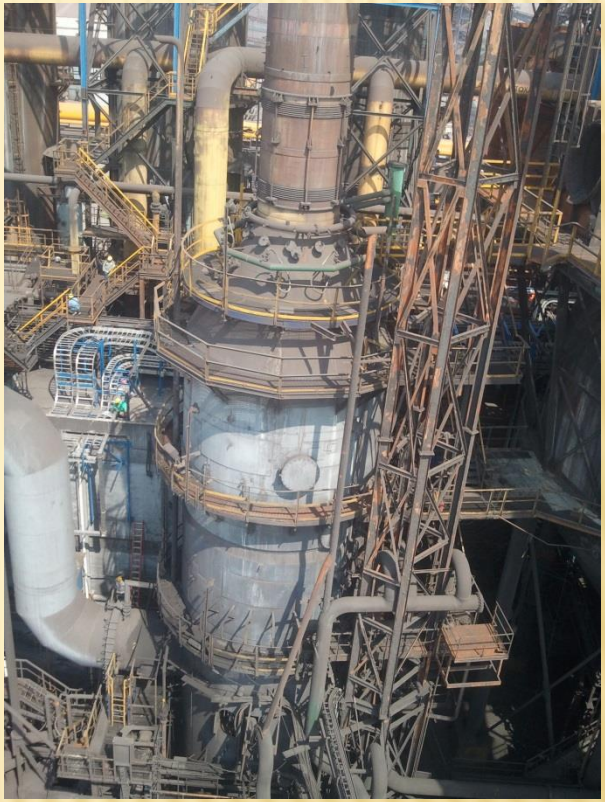

Pig iron production takes place in a blast furnace that is aimed to collect liquid iron, slag and flue gases formed as a result of reaction with C and CO

The liquid phases iron and slag in the blast furnace consist of solutions of Fe, C, Si, Mn, P and SiO_2, Al_2O_3, CaO, FeO respectively
Flue gases typically contain CO, CO_2 and N_2 as main components
Mathematical relationships of extensive thermodynamic properties, particularly G, H and S need to be considered for each solution in order to estimate the equilibrium condition parameters for maximum efficiency

Consider a general equilibrium:

$$aA + bB \rightarrow cC + dD$$

The general criterion for equilibrium under constant T and P is $\Delta G = 0$

$$\Delta G = \sum G_{products} - \sum G_{reactants}$$

$$= cG_C + dG_D - aG_A - bG_B$$

Recall that the complete differential of G is

$$d(nG) = (nV)dP - (nS)dT + \sum \mu_i \, dn_i$$

Consider the reaction in a mixture of ideal gases at constant composition and temperature ($dn_i = dT =$0)
The change in Gibbs free energy of each component as a function of its pressure is given as

$$\frac{\partial G_i}{\partial P_i} = V$$

$$\partial G_i = \frac{RT dP_i}{P_i}$$

$$\int \partial G_i = \int \frac{RT\,dP_i}{P_i}$$

$$G_i = G_i{}^o + RT \ln \frac{P_i}{P_i{}^o} = G_i{}^o + RT \ln P_i - 0$$

Since pressure of gases at standard conditions is assigned a value of 1 atm

The change in free energy of the system at constant temperature is

$$nG = \sum n_i G_i$$

$$d(nG) = \sum n_i\, dG_i + \sum G_i\, dn_i$$

$$\Delta(nG) = \sum \frac{RTn_i}{P_i} dP_i + \sum G_i\, dn_i$$

Since mole number and pressure of ideal gases are proportional, n_i / P_i is constant and since the total pressure of the system is constant, $\sum dP_i = 0$

$$\Delta G = \sum G_i\, dn_i$$

In the case of system equilibrium

$$\Delta G = \sum G_i \, dn_i = 0$$

$$\Delta G = \sum G_i{}^o \, dn_i + RT \sum \ln(P_i) \, dn_i = 0$$

The stoichiometric coefficients a, b, c, d can be used to represent dn_i, if the number of molecules of each component in the ideal gas mixture is relatively high:

$$cG_C{}^o + dG_D{}^o - aG_A{}^o - bG_B{}^o + RT \ln P_C{}^c + RT \ln P_D{}^d + RT \ln P_A{}^{-a} + RT \ln P_B{}^{-b} = 0$$

$$\boxed{\Delta G^o + RT \ln \frac{P_C{}^c P_D{}^d}{P_A{}^a P_B{}^b} = 0}$$

where $\Delta G^o = cG_C{}^o + dG_D{}^o - aG_A{}^o - bG_B{}^o$

Absolute Gibbs free energy or the chemical potential is computed as:

$$G_i = G_i{}^o + RT \ln a_i$$

where *a* can be taken as unity for condensed phases

The equation can be written for condensed phases as

$$\Delta G = \Delta G^o + RT \ln \frac{{a_C}^c {a_D}^d}{{a_A}^a {a_B}^b} = \Delta G^o + RT \ln Q$$

Q is called the reaction quotient

Q = *K* when $\Delta G = 0$

$$\Delta G = 0 = \Delta G^o + RT \ln K$$

ΔG^o is readily given in literature for most compounds at STP

Since $\left(\frac{\partial G^o}{\partial T}\right)_P = -S$,

$$\Delta G^o = \Delta H^o + T\left(\frac{\partial \Delta G^o}{\partial T}\right)_P$$

$$-RT \ln K = \Delta H^o - T\left(\frac{\partial (RT \ln K)}{\partial T}\right)_P$$

$$\frac{\partial (\ln K)}{\partial T} = \frac{\Delta H^o}{RT^2}$$

$$\frac{\partial (\ln K)}{\partial (1/T)} = -\frac{\Delta H^o}{R}$$

Van't Hoff equation

Example – $H_2(g) = 1/2O_2(g) + H_2O(g)$

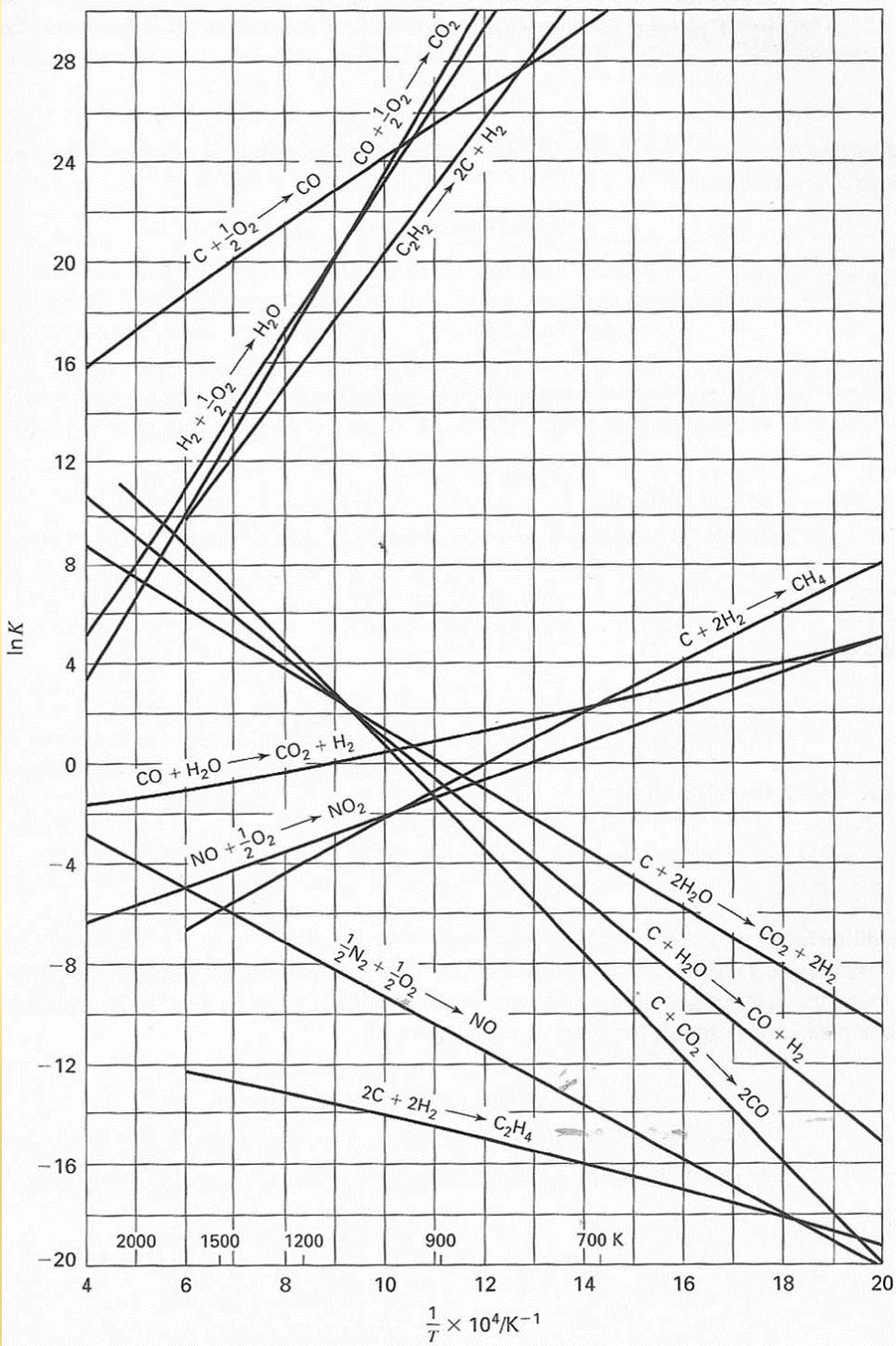

What is the enthalpy change of the reaction at 1000 K and the equilibrium composition at the same temperature?

Basis of the Ellingham Diagram

ΔG^o for any system can be calculated for any temperature since $\Delta G^o = \Delta H^o - T\Delta S^o$,

$$\Delta G^o = \Delta H^o{}_{298} + \int_{298}^{T} \Delta C_P dT - T\left(\Delta S^o{}_{298} + \int_{298}^{T} \frac{\Delta C_P dT}{T}\right)$$

where $C_P = a + bT + \frac{c}{T^2}$

and $\Delta C_P = \Delta a + \Delta bT + \frac{c}{T^2}$ where $\Delta a, b, c = \sum \Delta a, b, c_{products} - \sum \Delta a, b, c_{reactants}$

$$\Delta G^o = \Delta H^o{}_{298} + \int_{298}^{T} \left(\Delta a + \Delta bT + {}^{\Delta c}/_{T^2}\right) dT - T\left(\Delta S^o{}_{298} + \int_{298}^{T} \frac{\left(\Delta a + \Delta bT + {}^{\Delta c}/_{T^2}\right) dT}{T}\right)$$

$$\Delta G^o = \Delta H^o{}_{298} + \left(\Delta aT + \frac{\Delta bT^2}{2} - {}^{\Delta c}/_{T}\right)\Bigg]_{298}^{T} - T\left(\Delta S^o{}_{298} + \left(\Delta a \ln T \ + \Delta bT - {}^{\Delta c}/_{2T^2}\right)\Bigg]_{298}^{T}\right)$$

Replacement of the upper and the lower limits yields

$$\Delta G^o = I_o + I_1 T - \Delta aT \ln T - \frac{\Delta b}{2} T^2 - \frac{\Delta c}{2T}$$

where $I_o = \Delta H^o{}_{298} - \left(\Delta a 298 + \frac{\Delta b 298^2}{2} - {}^{\Delta c}/_{298}\right)$

$$I_1 = \Delta a - \Delta S^o{}_{298} + \Delta a \ln 298 \ + \Delta b 298 - {}^{\Delta c}/_{2*298^2}$$

Example - One important equilibrium between condensed phases such as metals and oxides and a gaseous phase such as oxygen is oxidation of metals

Consider the oxidation of copper

$$4\mathrm{Cu}(s) + \mathrm{O}_2(g) = 2\mathrm{Cu}_2\mathrm{O}(s)$$

$\Delta H^o{}_{298} = -334400\ \mathrm{J}$
$\Delta S^o{}_{298} = -152.07\ \mathrm{J/K}$

$$\Delta C_P = 4.18 + 0.01839T + \frac{1.67 * 10^5}{T^2}\ \mathrm{J/K}$$

$I_o = -334400 - 1500$
$I_1 = 4.18 + 152.07 + 28.35$

Using the above thermochemical data

$$\Delta G^o = -335900 + 184.59T - 4.18T \ln T - 0.0092T^2 - \frac{0.84 * 10^5}{T}\ \mathrm{J}$$

Alternatively the standard free energy for formation of pure Cu_2O from pure Cu and oxygen is

$$\Delta G^o = RT \ln P_{O2}(eqm)$$

Experimental variation of ΔG^o with T can be calculated from the measured oxygen partial pressure $P_{O2}(eqm)$ that is in equilibrium with Cu and Cu_2O

When experimental ΔG^o vs T is fit to

$$\Delta G^o = A + BT \log T + CT$$

$$\Delta G^o = -338580 - 32.77T \log T + 246.62T \text{ J}$$

If a 2-term fit is used

$$\Delta G^o = A + BT$$

$$\Delta G^o = -328580 + 137.94T \text{ J}$$

The comparison of ΔG^o calculated from the thermochemical data and experimental data is made, the difference in temperature range 400 to 1200 K is seen between 293 to 794 J

The comparison of ΔG^o calculated from the experimental data and 2-term fit shows that the difference in the 400 to 1200 K temperature range is even less, between 286 to 788 J

T (K)	Thermochemical	Experimental	2-term fit	A-B	B-C	A-C
400	-273748	-274041	-273324	293	-717	-424
600	-244655	-245241	-245736	586	495	1081
800	-216566	-217360	-218148	794	788	1582
1000	-189480	-190274	-190560	794	286	1080
1200	-163270	-163689	-162972	419	-717	-298

Table shows that overall difference between ΔG^o calculated from the thermochemical data and 2-term fit in the temperature range is at most 1.6 kJ which is within the experimental error for most of the ΔG^omeasurements

Therefore the variation of $\Delta G^o$with temperature for oxidation and sulfidation reactions can be approximated to linear forms

This observation lead to representation of the reaction free energies as Ellingham diagram:
Ellingham plotted the experimentally determined ΔG^o values as a function of T for the oxidation and sulfidation of a series of metals

The general form of the relationships approximated to straight lines over temperature ranges in which no change in physical state occurred

The complex terms TlnT, T^2 and 1/T does not affect the linearity of the curves for the considered range

$\Delta G^o = \Delta H^o - T\Delta S^o$
$\Delta G^o = A + BT$

A, which is the intercept at 0 K, is the temperature independent ΔH^o
B, the slope, $-\Delta S^o$

These approximations imply that $\Delta C_P \approx 0$ for oxidation reactions

Another important characteristic of Ellingham diagram is that; all the lines represent reactions involving one mole of oxygen:

$$\frac{2x}{y}\mathrm{M} + \mathrm{O_2} \rightarrow \frac{2}{y}\mathrm{M_xO_y}$$

Therefore, the ordinate ΔG^o of all the oxidation reactions become $RT \ln P_{O2}(eqm)$

Almost all the ΔG^o lines have positive slopes since $\Delta S^o < 0$:
$\mathrm{M(s)} + \mathrm{O_2}(g) \rightarrow \mathrm{MO_2}(s)$
$\Delta S^o = \Delta S^o{}_{MO2} - \Delta S^o{}_M - \Delta S^o{}_{O2}$

$S^o{}_{O2}$ is generally dominant in the temperature range where M and MO_2 are solid
So $\Delta S^o \approx -S^o{}_{O2}$

The slopes are approximately equal in the temperature range where metal and oxide are solid
Therefore almost all the lines are parallel to each other in this temperature range

Examples

$$2\mathrm{Ni}(s) + \mathrm{O}_2(g) \rightarrow 2\mathrm{NiO}(s)$$

$$S^o{}_{O2} = 205.11 \frac{J}{mol.K}$$

$$S^o{}_{Ni(s)} = 29.8 \frac{J}{mol.K}$$ Standard entropies at 298 K

$$S^o{}_{NiO(s)} = 38.09 \frac{J}{mol.K}$$

$$\Delta S^o = -188.53 \text{ J/K}$$

$$\mathrm{Sn(s)} + \mathrm{O}_2(g) \rightarrow \mathrm{SnO}_2(s)$$

$$S^o{}_{Sn(s)} = 51.49 \frac{J}{mol.K}$$

$$S^o{}_{SnO2(s)} = 48.59 \frac{J}{mol.K}$$ Standard entropies at 298 K

$$\Delta S^o = -208.04 \text{ J/K}$$

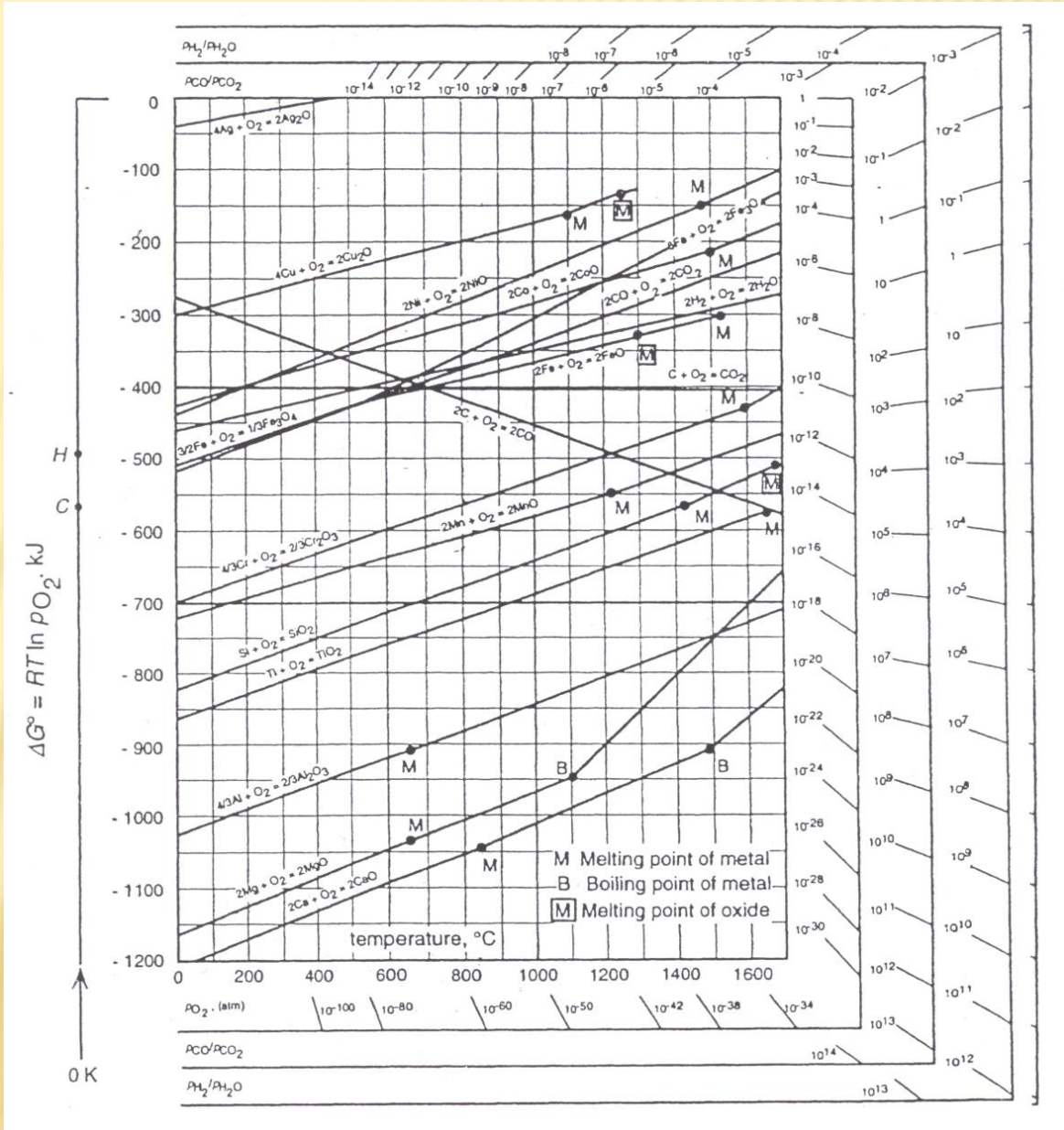

The exceptions to the general trends in oxidation lines are

$C(s) + O_2(g) \rightarrow CO_2(g)\ \Delta S^o \approx 0$

and

$2C(s) + O_2(g) \rightarrow 2CO(g)\ \Delta S^o > 0$

Lines on Ellingham diagrams often have sharp breaks in them which are caused by phase transformations

The straight line representation of ΔG^o vs T relationships are valid if there is no physical change taking place for any one of the components taking part in the reaction equilibrium

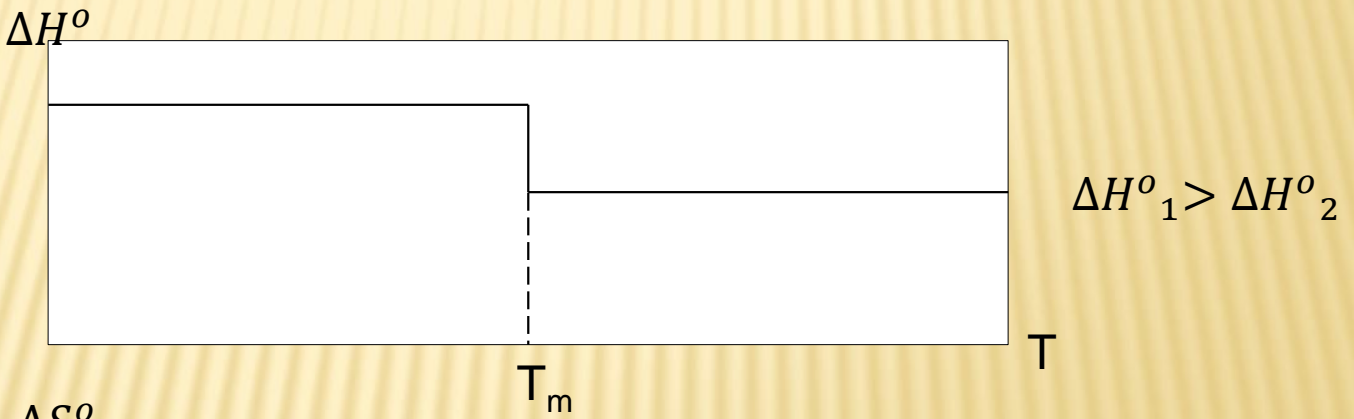

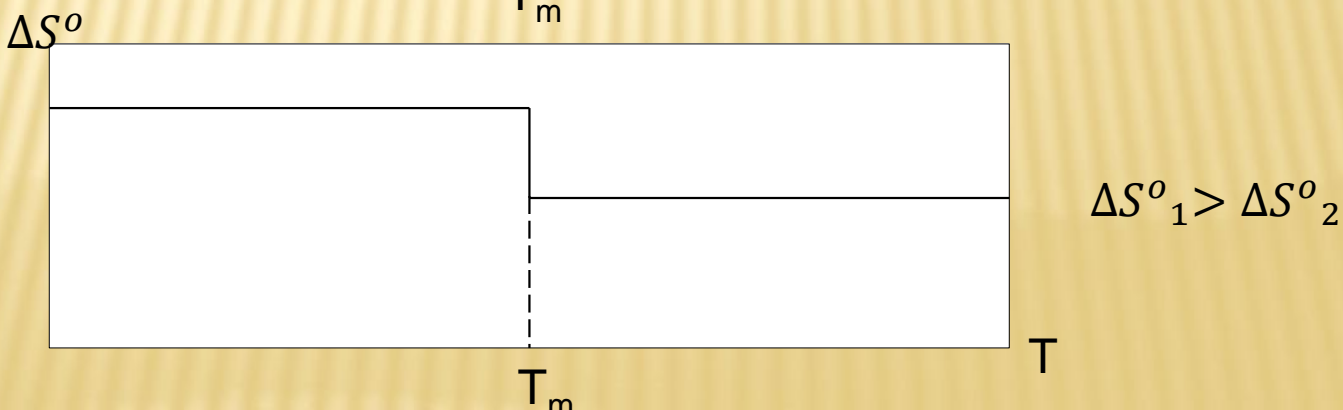

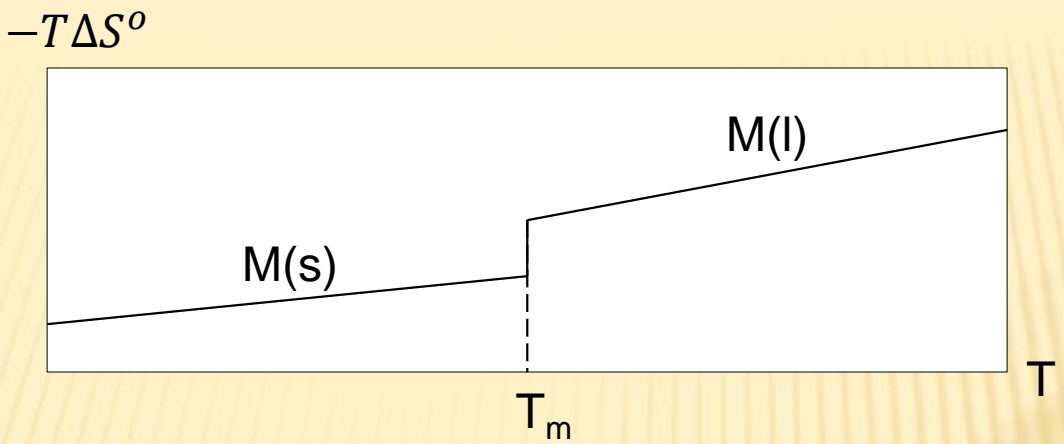

Consider the transformation of M(s) to M(l) at Tm

$\mathrm{M}(s) + \mathrm{O}_2(g) \rightarrow \mathrm{MO}_2(g)$ 1

$\mathrm{M}(l) + \mathrm{O}_2(g) \rightarrow \mathrm{MO}_2(g)$ 2

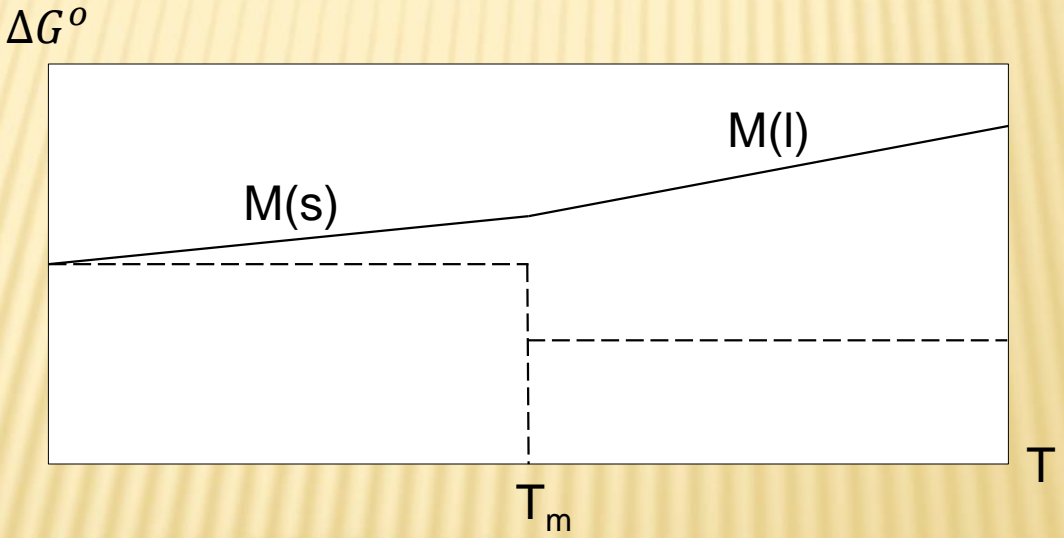

The net effect of phase transformation of a reactant from a low temperature to a high temperature phase is an increase in slope

Consider the transformation of product $MO_2(s)$ to $MO_2(l)$ at T_m

$$M(s) + O_2(g) \rightarrow MO_2(s) \qquad 1$$

$$M(s) + O_2(g) \rightarrow MO_2(l) \qquad 2$$

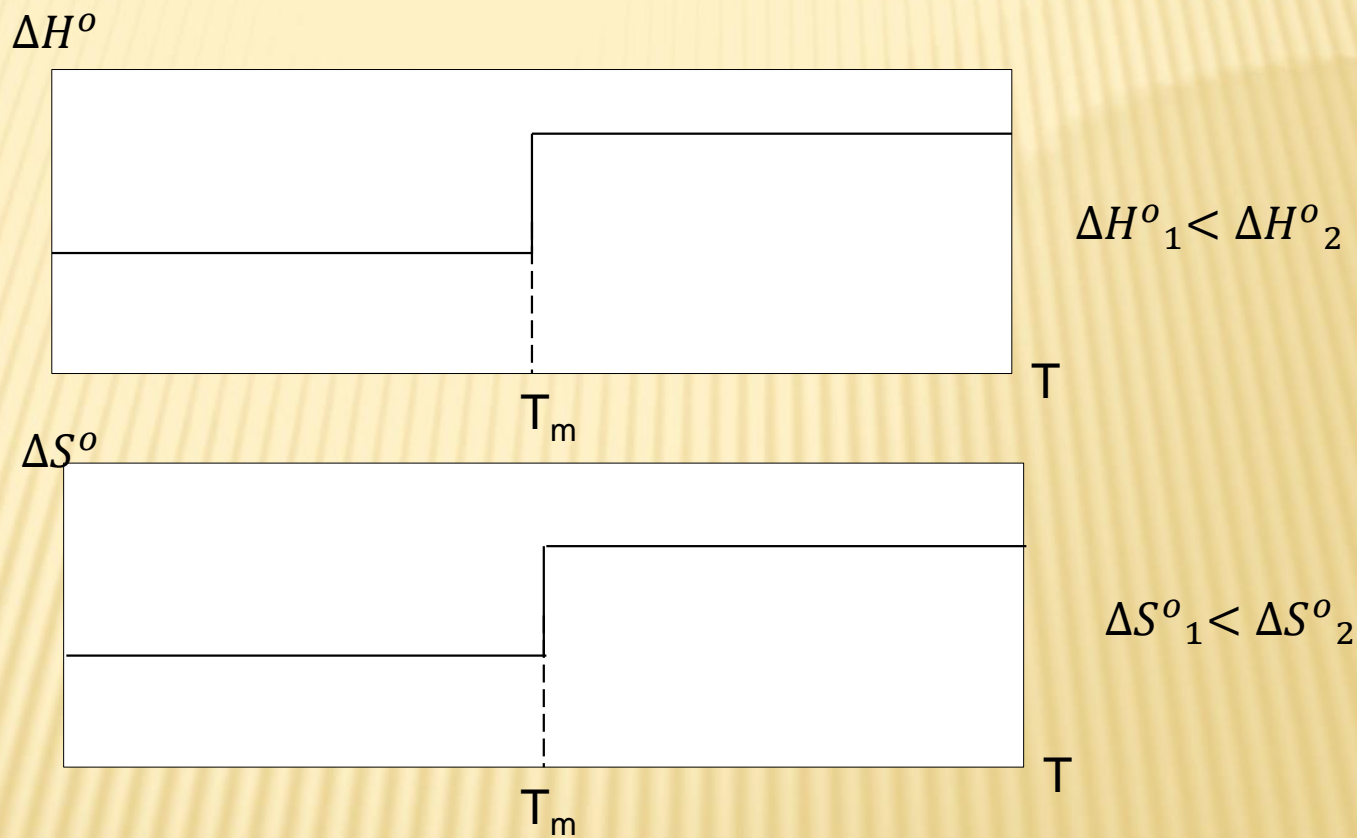

$-T\Delta S^o$

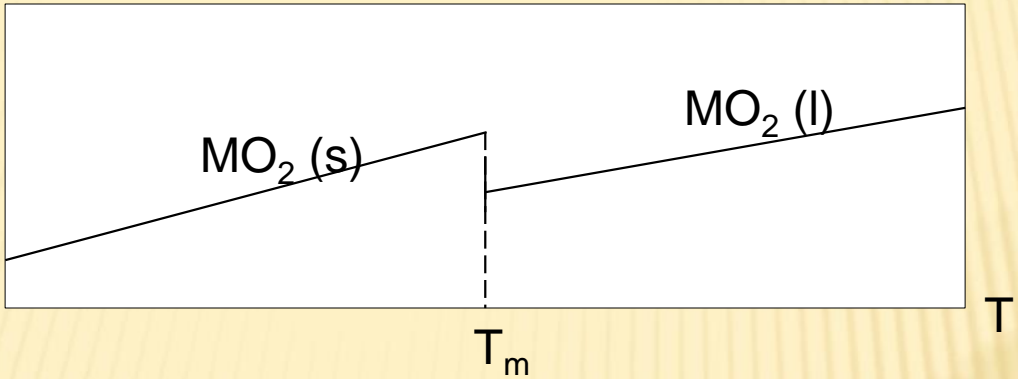

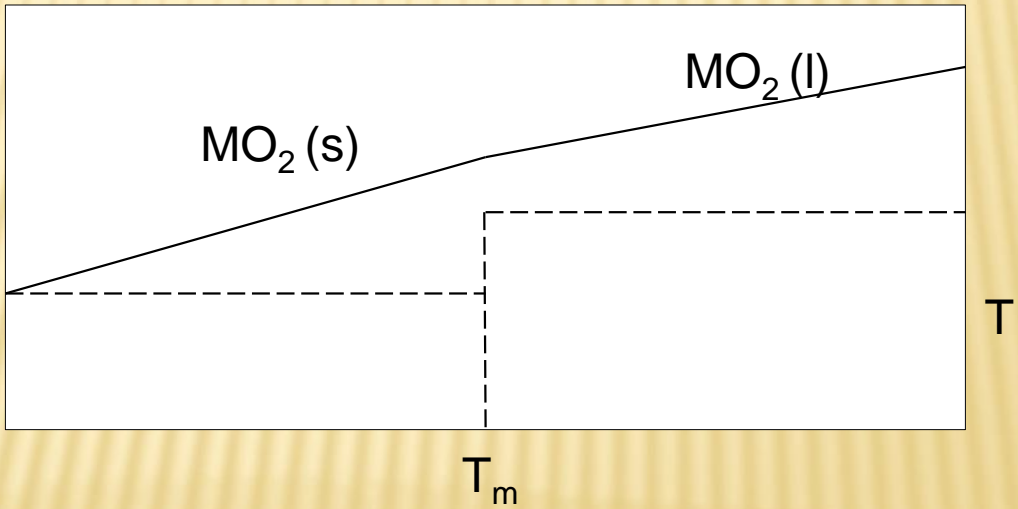

The net effect of phase transformation of a product from a low temperature to a high temperature phase is a decrease in slope

ΔG^o

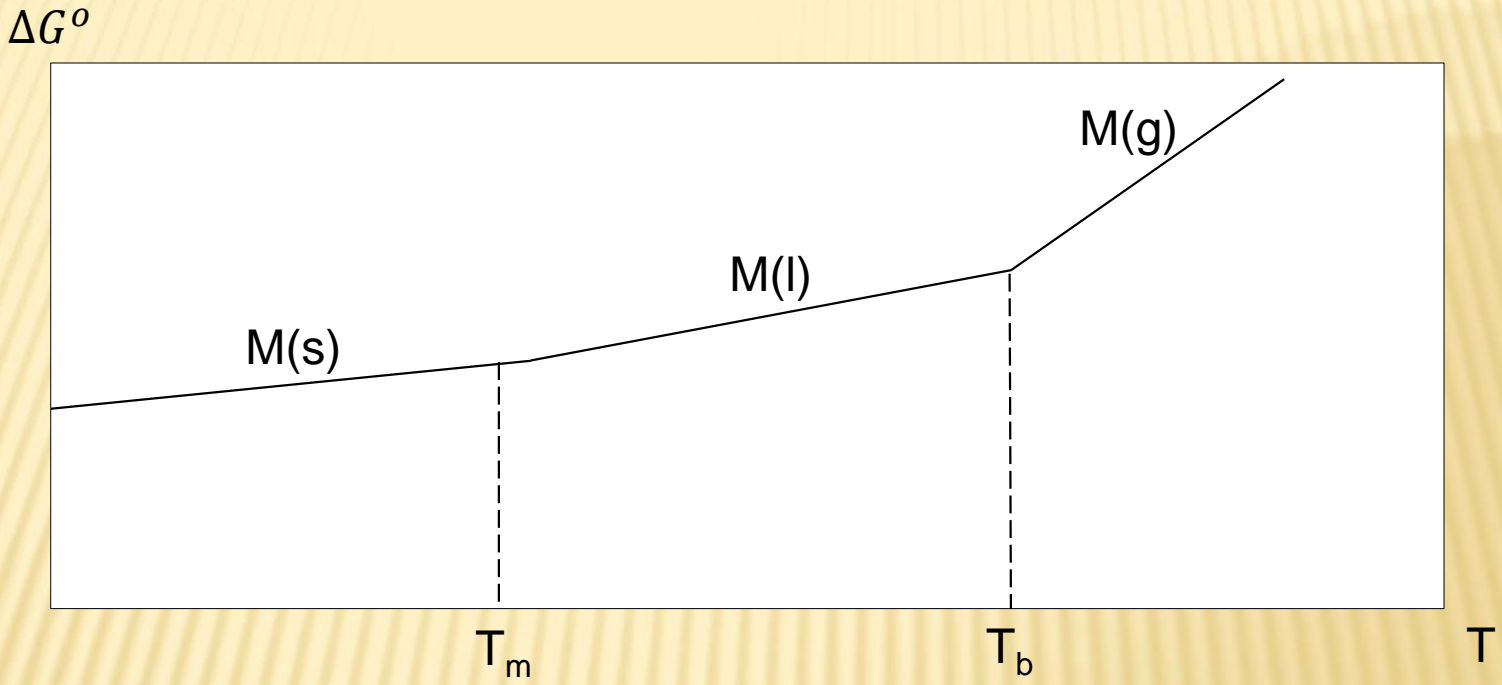

Effect of evaporation on ΔG^o vs T plots is similar to melting, but more pronounced since $\Delta H^o{}_v$ is about 10 times greater than $\Delta H^o{}_m$

Slope changes for allotropic transformations will be less than that for melting

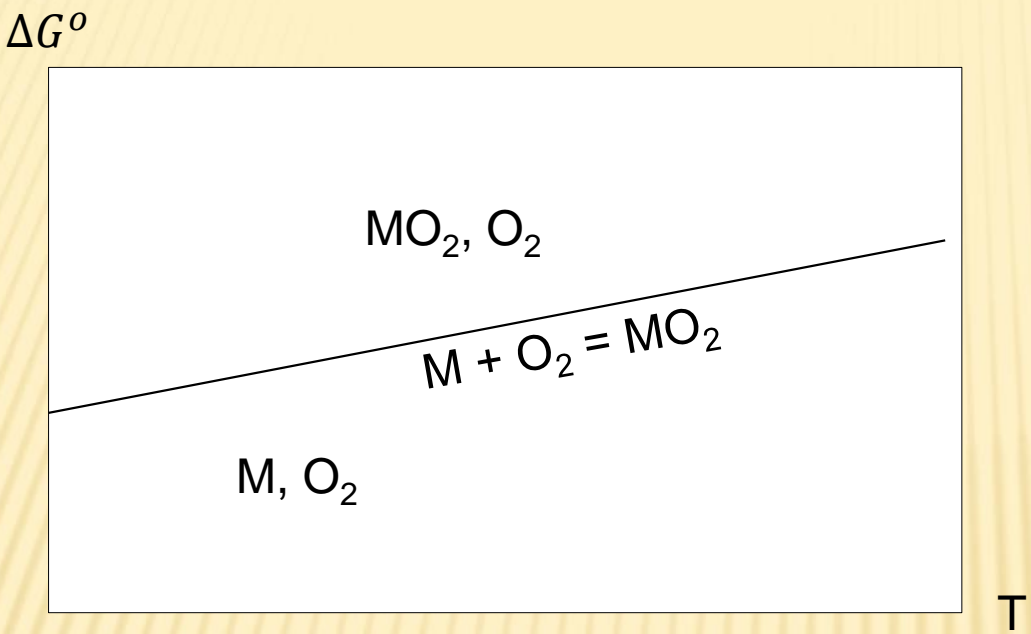

The Ellingham line for the M/MO_2 equilibrium is shown in the figure

$\Delta G = 0$ all along the line and oxygen partial pressure is P_{O2}(eqm)
Let the partial pressure of oxygen be P_{O2}(actual) when a metal is exposed to an oxidizing atmosphere

$$\Delta G = \Delta G^o + RT \ln \frac{1}{P_{O2}(actual)}, \qquad \Delta G = RT \ln P_{O2}(eqm) - RT \ln P_{O2}(actual)$$

At any point above the line, $P_{O2}(actual) > P_{O2}(eqm)$, then $\Delta G < 0$
This implies that MO_2 formation is spontaneous and MO_2 is stable above the line

At any point below the line, $P_{O2}(actual) < P_{O2}(eqm)$, then $\Delta G > 0$
This implies that MO_2 formation is impossible and M is stable below the line

Most of the lines on Ellingham diagram are almost parallel to each other

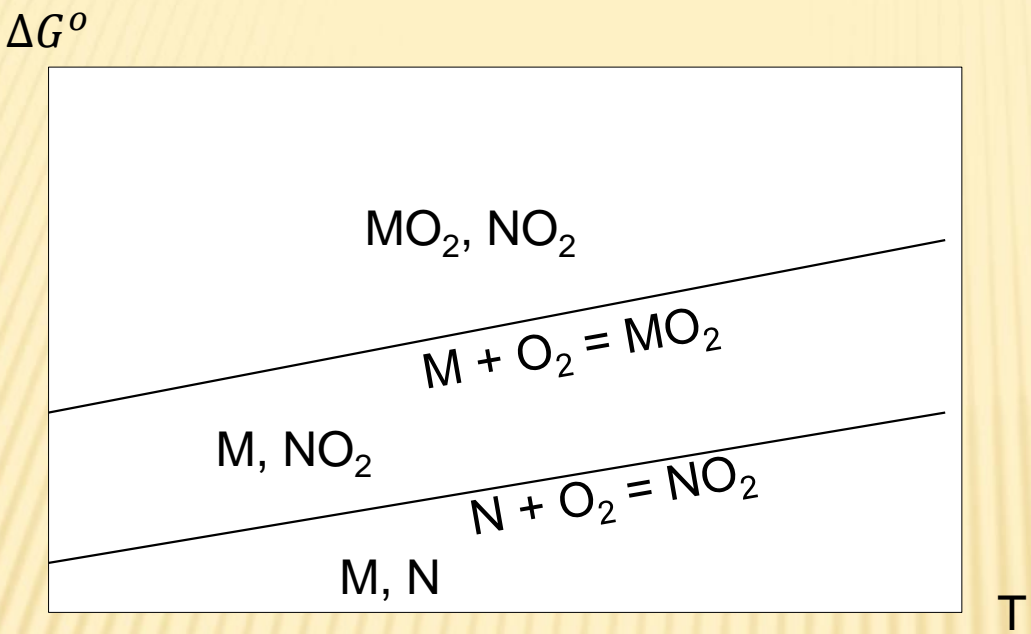

Consider the Ellingham lines for the M/MO_2 and N/NO_2 equilibria:

The oxide with the larger region of stability is more stable
It is evident from the figure that NO is relatively more stable than MO

The element with the more stable oxide is more reactive
The element of the less stable oxide is more stable in elemental form, M is more stable than N

$$2\mathrm{MO}(s) \rightarrow 2\mathrm{M}(s) + \mathrm{O}_2(g)$$

$$2\mathrm{N}(s) + \mathrm{O}_2(g) \rightarrow 2\mathrm{NO}(s)$$

$$2\mathrm{MO}(s) + 2\mathrm{N}(s) \rightarrow 2\mathrm{M}(s) + 2\mathrm{NO}(s) \text{ Net reaction}$$

Ellingham lines sometimes intercept each other

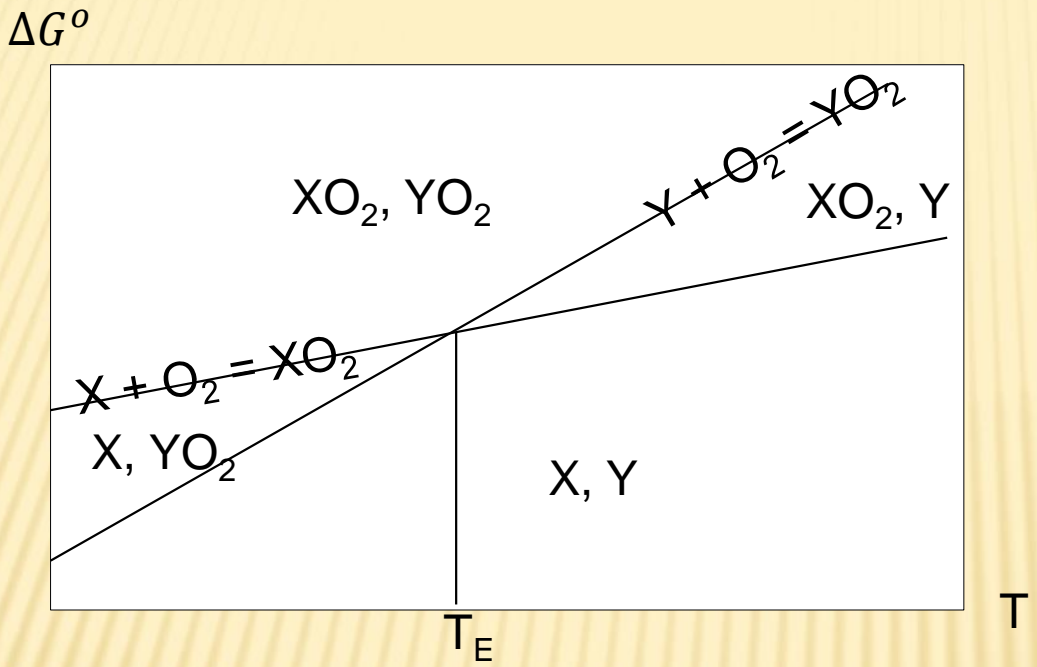

Consider the two lines for X/XO and Y/YO equilibria:

Relative stability of oxides changes with temperature in this case
Below the equilibrium temperature, YO_2 is more stable, XO_2 becomes more stable above T_E
All the components X, Y, XO_2, YO_2 coexist at the equilibrium temperature

There is no stability region for Y and XO_2 together below T_E, and for X, YO_2 together above T_E
If Y and XO_2 are brought together at a temperature below T_E, Y will be oxidized while XO_2 will be reduced

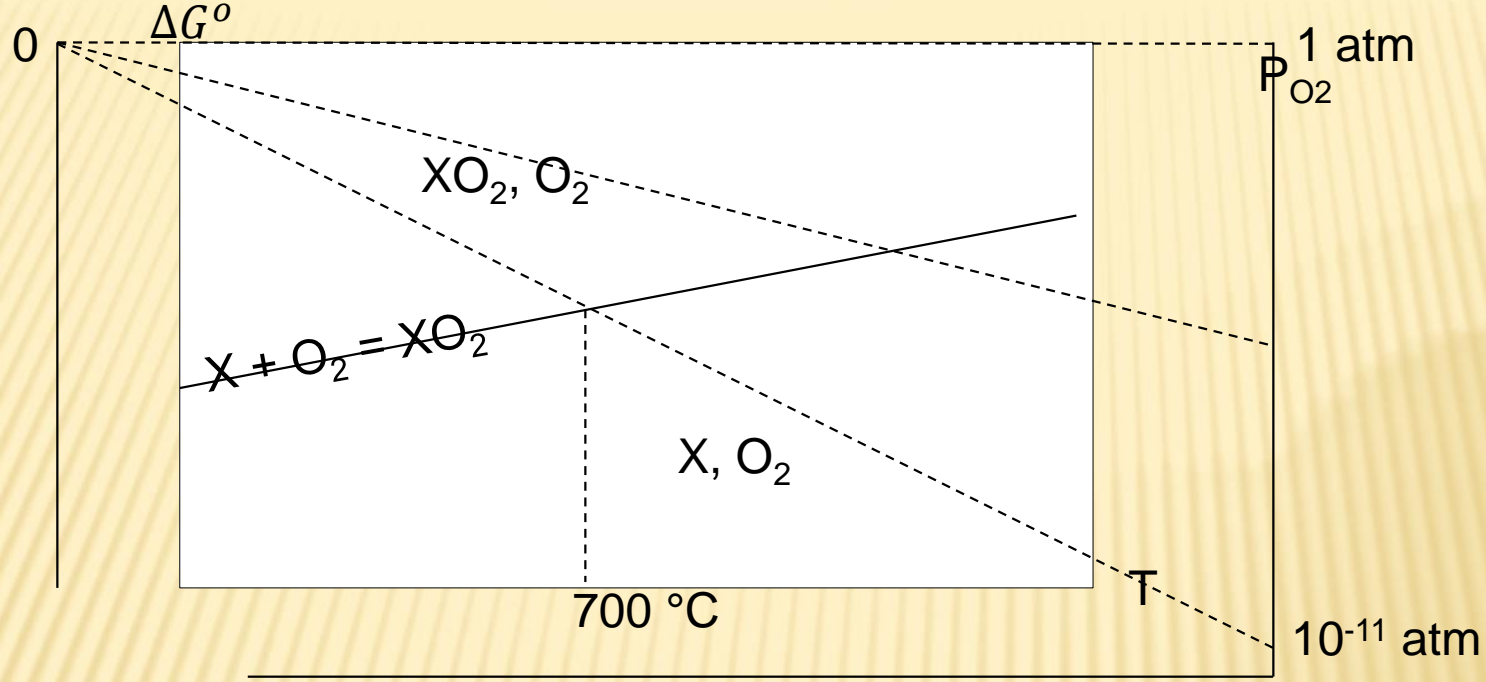

Partial pressure grid lines

Ellingham diagram offers a simple and useful way to estimate equilibrium oxygen pressures as a function of temperature

For constant P_{O2} values, ΔG^o vs T is represented by straight lines with R lnP_{O2}slope and $\Delta G^o = 0$ intercept

Constant oxygen partial pressures can be read from the oxygen partial pressure axis when these lines are superimposed

The intersections of the constant oxygen partial pressure lines and the X-XO_2 equilibirum line give the equilibrium oxygen partial pressures for this reaction at various temperatures

Oxygen partial pressure at 700 °C, in equilibrium with X and XO_2 is 10^{-11}atm

Oxide is stable if the oxide lines are under the partial pressure line at a temperature

Practice Questions

1. What are the most and least stable metals at room temperature according to the Ellingham diagram?
2. What are the most and least stable oxides at 1400 C according to the Ellingham diagram?
3. Why are the slopes of many of the lines on the Ellingham diagram almost identical? What are the exceptions?
4. What is the best reducing element at very high temperature (>2000 C)?
5. Which metal oxides can CO reduce at all temperatures?
6. What is the oxygen partial pressure that is in equilibrium with Ca and CaO at 1500 C?
7. What is the highest oxygen partial pressure that is in equilibrium with Mg at room temperature?
8. What is the lowest CO/CO_2 pressure ratio that is in equilibrium with Ca at 1400 C
9. Which elements can reduce Cr_2O_3 to Cr at 500 C?
10. Which oxides can Al reduce at 1000 C?
11. A smelting furnace is run at 1800 °C and 10^{-14} atm partial oxygen pressure to reduce Cr_2O_3. Engineer in charge of production wants to reduce the temperature to cut electrical costs. How many degrees should furnace temperature be lowered while keeping oxygen pressure constant?
12. What should the temperature of a furnace to reduce Cu_2O by solid carbon ($C + O_2 = 2CO$) be set minimally? How does the reaction quotient K for the overall reduction reaction with increasing temperature?
13. Is Mn stable at an oxygen partial pressure of 10^{-22} atm and 800 °C? If not, what should be done to obtain Mn at this condition?
14. Will the reaction

$2Cu(l) + ½ O_2(g) = Cu_2O(s)$

go spontaneously to the right or to the left at 1500 C when oxygen pressure is 1 atm?
15.

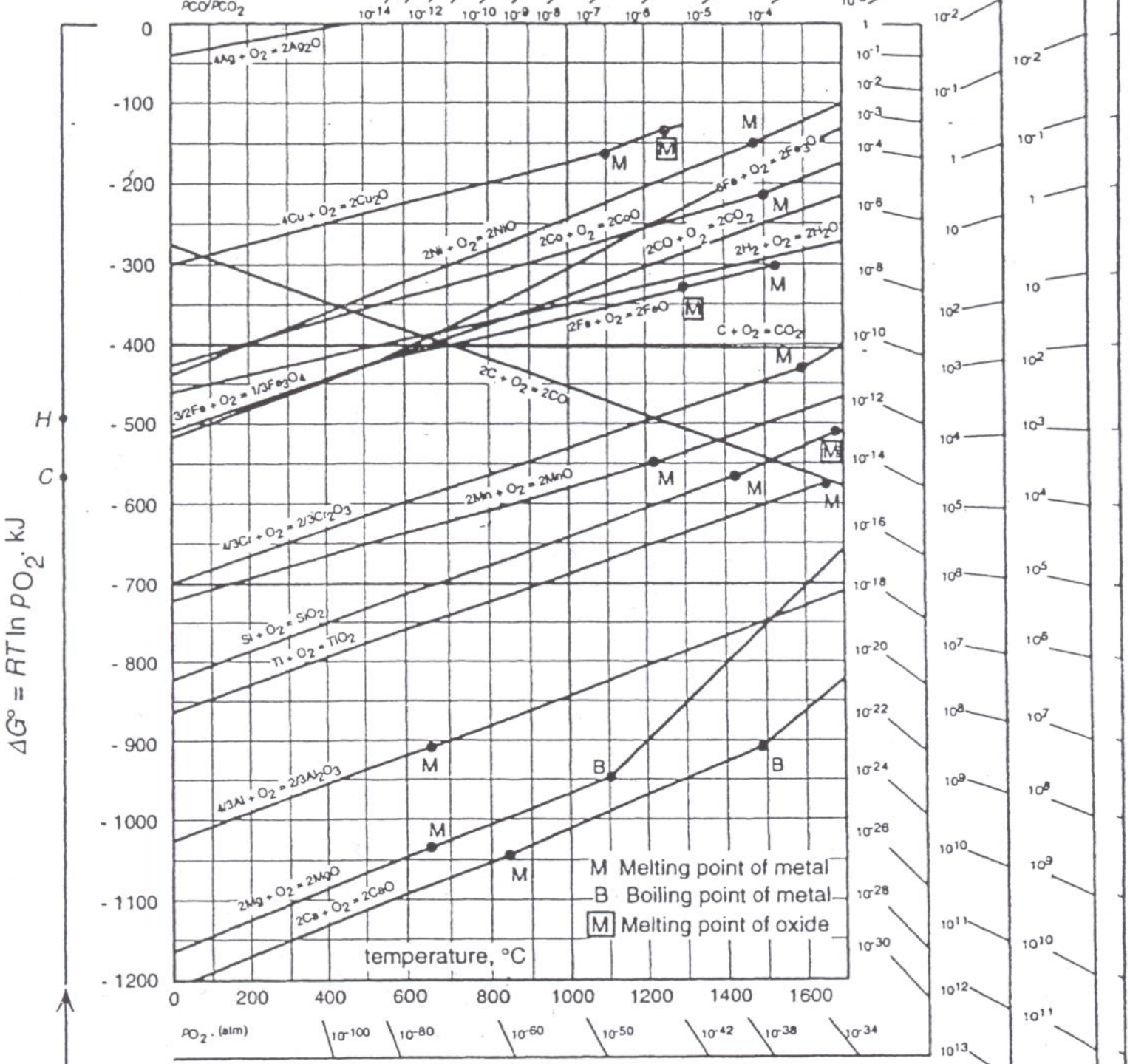

At what partial oxygen pressure will above reaction spontaneously go in the other direction?

PCO/PCO2
4Ag + O2 = 2Ag2O
4Cu + O2 = 2Cu2O
2Ni + O2 = 2NiO
2Co + O2 = 2CoO
4Fe + O2 = 2Fe2O3
2CO + O2 = 2CO2
2H2 + O2 = 2H2O
2Fe + O2 = 2FeO
C + O2 = CO2
2C + O2 = 2CO
3/2Fe + O2 = 1/3Fe3O4
2Mn + O2 = 2MnO
4/3Cr + O2 = 2/3Cr2O3
Si + O2 = SiO2
Ti + O2 = TiO2
4/3Al + O2 = 2/3Al2O3
2Mg + O2 = 2MgO
2Ca + O2 = 2CaO
M Melting point of metal
B Boiling point of metal
M Melting point of oxide
temperature, °C
ΔG° = RT ln pO2, kJ
PO2, (atm)
H
C